Area and Perimeter of Rectangles: Worksheet 1

Find the area and perimeter of the rectangles using any method you want. Show your work on the worksheet. Also, do not forget to include units.

1)

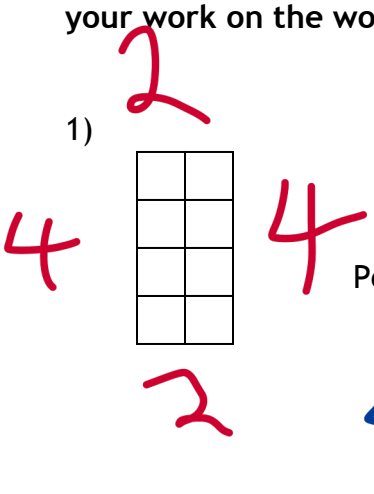

Area 4

Perimeter 12

2)

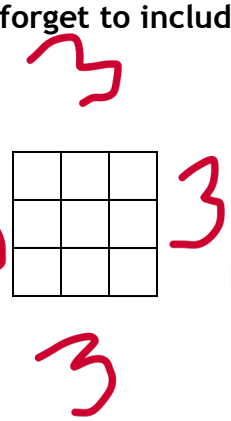

Area 9

Perimeter 12

3)

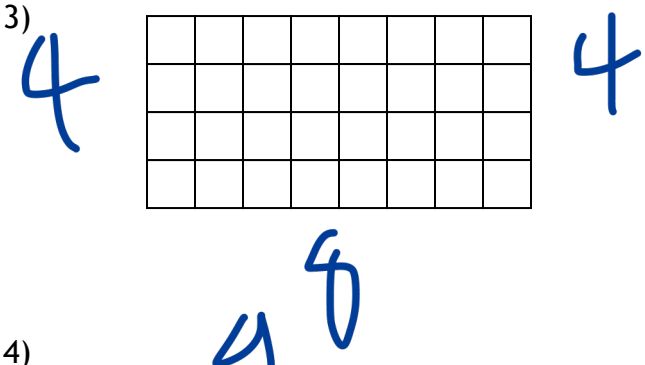

Area 32

Perimeter 24

4)

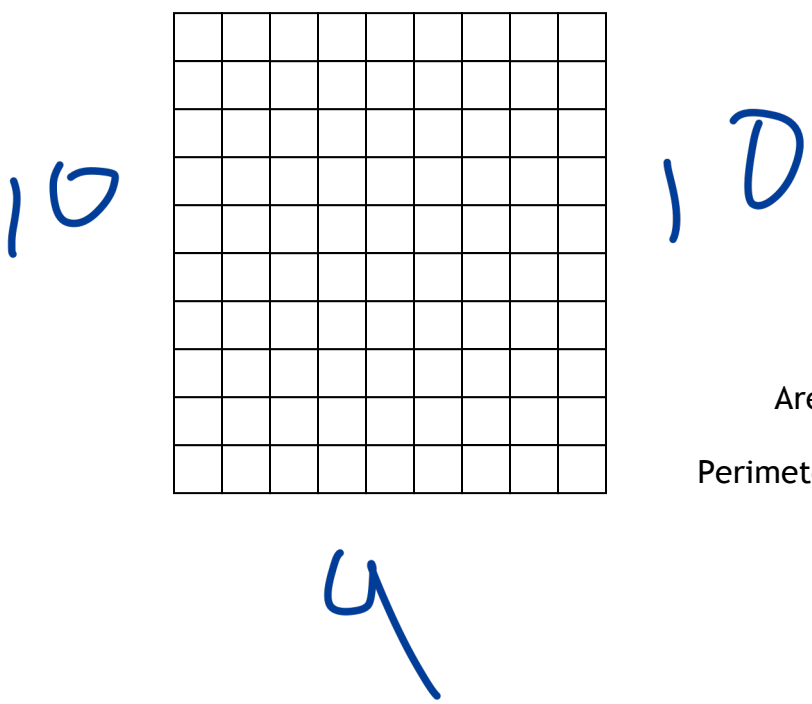

Area 90

Perimeter 38